EAD Educational Group

ead online classes

EAD ONLINE CLASSES

Objective Book for

Electrical-JE

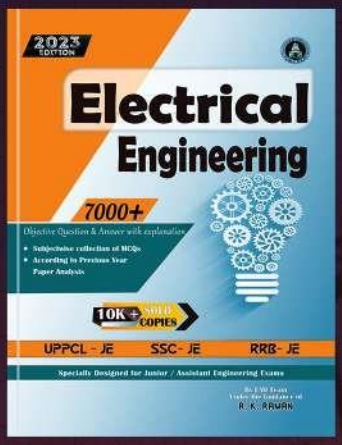

Electronics-JE

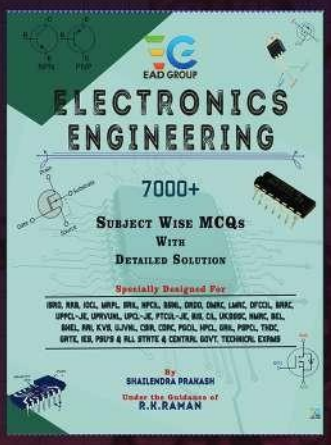

ITI-Electrician

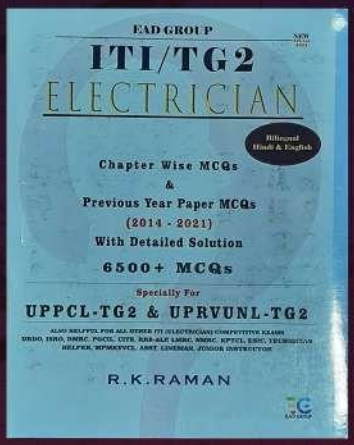

JE Short Notes

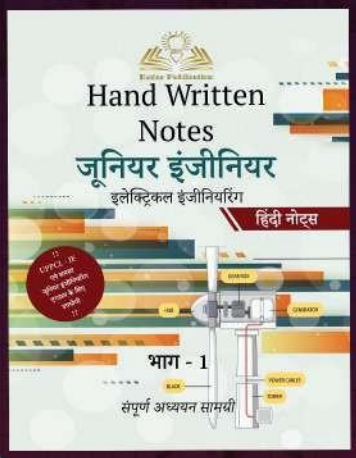

Buy our Books at:-

eadbooks.in

Amazon

Exam Targeted:-

UPPCL-JE, SSC-JE RRB-JE
PGCIL-DT,DFCCIL-JE, ITI Etc.

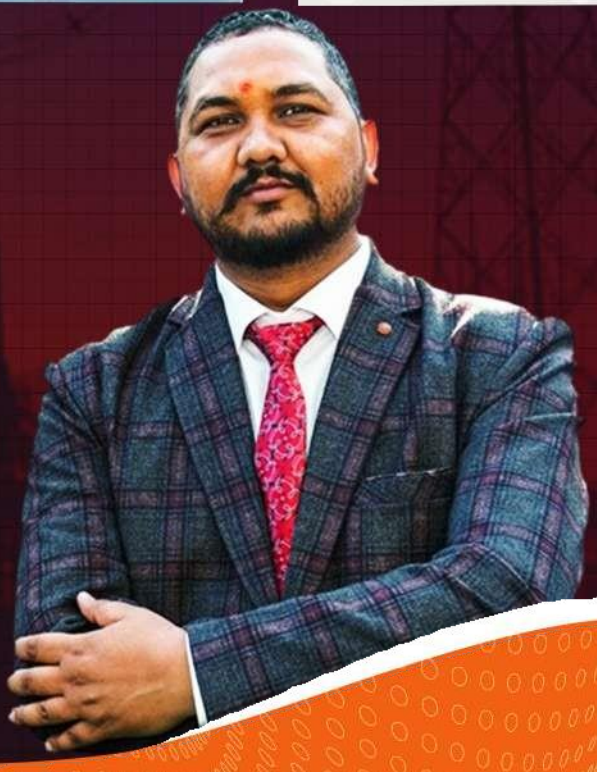

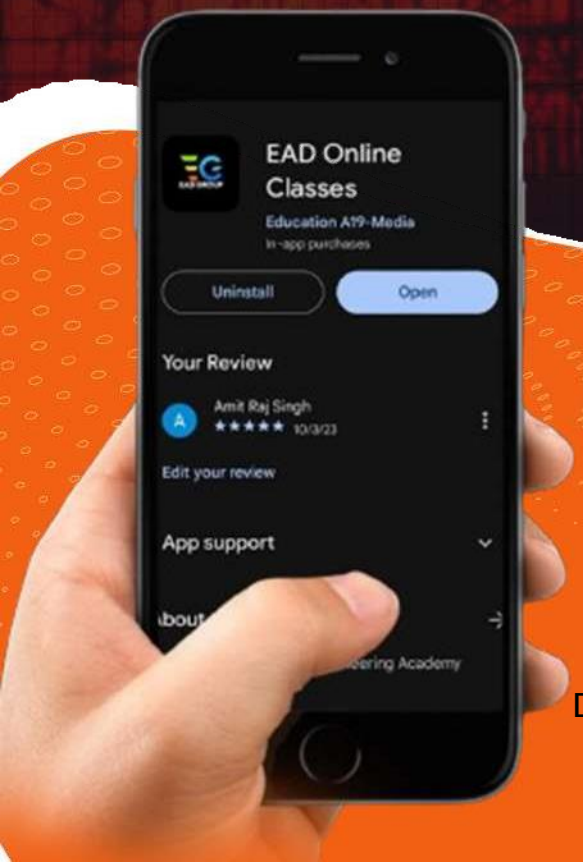

Raman sir
Electrical Engg. Expert

LOCATION

DEHRADUN CENTRE
EAD Educational Group, Pithuwalan kalan, Dehradun (UK)

PRAYAGRAJ CENTRE
EAD Educational Group, Horizon public school, Pandey Tower,Om gayatari nagar, Near shiv chowraha , Salori Prayagraj (UP)

Contact us:-
9389976136

Download EAD Online Classes application on playstore

RAILWAY RECRUITMENT BOARDS
रेलवे भर्ती बोर्ड

Roll No:	
Participants Name:	
Test Center Name:	ION DIGITAL ZONE IDZ Dhanbad
Test Date:	22/01/2019
Test Time:	12:30 PM - 3:00 PM
Subject:	**Part A and Exam Trade : Electrician**

1. Options shown in green color with a tick icon are correct
2. Chosen option on top right of the question indicates the option selected by the candidate
3. The numbers indicated against the Question ID and Option ID are the numbers to be noted and used for raising objections

Section : **Part A**

Q.1 Identify the one that is not a Class 1 lever.

Ans
✗ 1. Pliers
✗ 2. Scissors
✗ 3. See-saw
✓ 4. Nut cracker

Question ID : **9623407561**
Option 1 ID : **96234030241**
Option 2 ID : **96234030242**
Option 3 ID : **96234030244**
Option 4 ID : **96234030243**
Status : **Answered**
Chosen Option : **3**

Q.2 Find the odd word from the given alternatives.

Ans
✗ 1. Compact disc
✗ 2. Ball
✓ 3. Chessboard
✗ 4. Drum

Question ID : **9623407619**
Option 1 ID : **96234030476**
Option 2 ID : **96234030474**
Option 3 ID : **96234030475**
Option 4 ID : **96234030473**
Status : **Answered**
Chosen Option : **3**

EAD Educational Group

Q.3 Select the word that is related to the third word in the same way as the second word is related to the first word.

Liquid : Oil :: Gas : ?

Ans
1. Phase
2. Solid
3. Air
4. Fuel

Question ID : **9623407601**
Option 1 ID : **96234030401**
Option 2 ID : **96234030402**
Option 3 ID : **96234030404**
Option 4 ID : **96234030403**
Status : **Answered**
Chosen Option : **3**

Q.4 In the question, two statements are given, followed by three conclusions, I, II and III. You have to consider the statements to be true even if it seems to be at variance from commonly known facts. You have to decide which of the given conclusions, if any, follow(s) from the given statements.

Statement 1 : All wax are crayons.
Statement 2 : Some wax are pastels.

Conclusion I : Some pastels are crayons.
Conclusion II : All crayons are pastels.
Conclusion III : No crayons are pastels.

Ans
1. Only conclusion II follows
2. Only conclusion I follows
3. Only conclusion III follows
4. None of the conclusions follows

Question ID : **9623407612**
Option 1 ID : **96234030446**
Option 2 ID : **96234030445**
Option 3 ID : **96234030447**
Option 4 ID : **96234030448**
Status : **Marked For Review**
Chosen Option : **2**

Q.5 A series is given, with one term missing. Choose the correct alternative from the given ones that will complete the series.

UTS, QPO, MLK, IHG, ?

Ans
1. EDC
2. GFE
3. FED
4. DCB

Question ID : **9623407603**
Option 1 ID : **96234030411**
Option 2 ID : **96234030412**
Option 3 ID : **96234030409**

EAD Educational Group

Option 4 ID : **96234030410**
Status : **Answered**
Chosen Option : **1**

Q.6 When did the Constituent Assembly of India meet for the first time?

Ans
✗ 1. 26th December 1946
✓ 2. 9th December 1946
✗ 3. 26th November 1956
✗ 4. 19th December 1946

Question ID : **9623407534**
Option 1 ID : **96234030136**
Option 2 ID : **96234030133**
Option 3 ID : **96234030134**
Option 4 ID : **96234030135**
Status : **Marked For Review**
Chosen Option : **3**

Q.7 Name the writer of the Book " One life is not Enough"

Ans
✗ 1. Mani Shankar Aiyar
✗ 2. Shashi Tharoor
✓ 3. Natwar Singh
✗ 4. Karan Singh

Question ID : **9623407533**
Option 1 ID : **96234030132**
Option 2 ID : **96234030129**
Option 3 ID : **96234030130**
Option 4 ID : **96234030131**
Status : **Not Answered**
Chosen Option : **--**

Q.8 The relative density of gold is 19.3. Its density in SI unit is:

Ans
✓ 1. 19.3×10^3 kg/m^3
✗ 2. 1.93×10^2 kg/m^3
✗ 3. 19.3×10^2 kg/m^3
✗ 4. 19.3 kg/m^3

Question ID : **9623407545**
Option 1 ID : **96234030179**
Option 2 ID : **96234030180**
Option 3 ID : **96234030178**
Option 4 ID : **96234030177**
Status : **Marked For Review**
Chosen Option : **1**

Q.9 Choose the figure that is different from the rest.

EAD Educational Group

Ans

✗ 1. 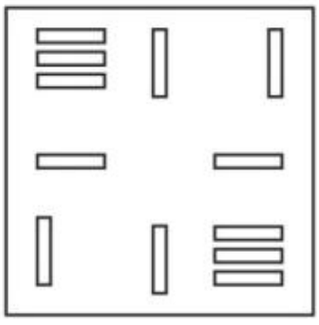

✓ 2. 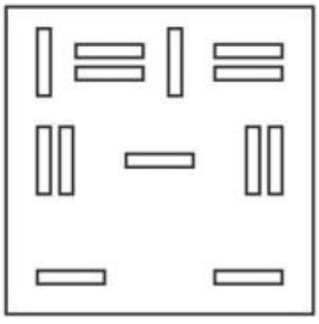

✗ 3. 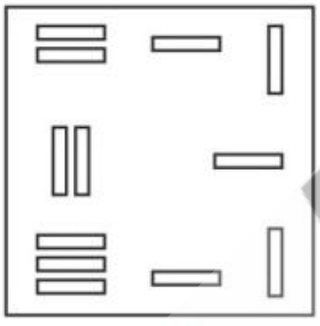

✗ 4. 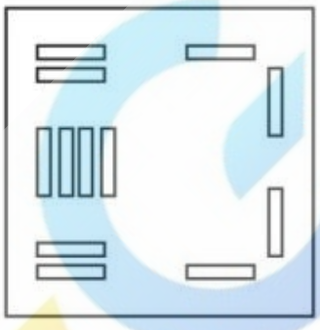

Question ID : **9623407622**
Option 1 ID : **96234030486**
Option 2 ID : **96234030487**
Option 3 ID : **96234030485**
Option 4 ID : **96234030488**
Status : **Answered**
Chosen Option : **2**

Q.10 A cubical block of side 10 cm and with a mass of 600 g floats in water. How much of the cube is submerged?

Ans ✓ 1. 60%

EAD Educational Group

✗ 2. 40 %

✗ 3. 50%

✗ 4. 30%

Question ID : **9623407543**
Option 1 ID : **96234030172**
Option 2 ID : **96234030170**
Option 3 ID : **96234030171**
Option 4 ID : **96234030169**
Status : **Answered**
Chosen Option : **1**

Q.11 Which of the following venn diagrams best represents the relationship between apples, fruits and eatables?

Ans

✓ 1.

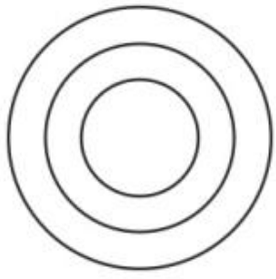

✗ 2.

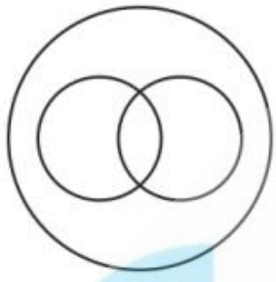

✗ 3.

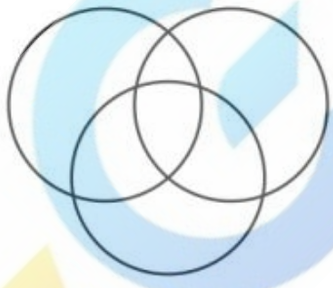

✗ 4.

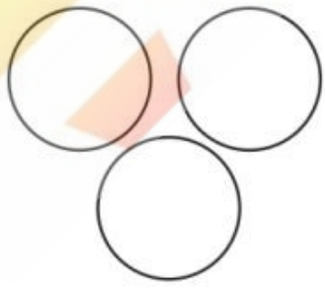

Question ID : **9623407614**
Option 1 ID : **96234030454**
Option 2 ID : **96234030456**
Option 3 ID : **96234030455**

EAD Educational Group

Option 4 ID : **96234030453**
Status : **Answered**
Chosen Option : **1**

Q.12 ΔABC is similar to ΔRST. If the ratio of altitudes of ΔABC : ΔRST is 1 : 4 and if RS = 6 cm, then find the length of AB.

Ans
✗ 1. 3 cm
✗ 2. 2 cm
✓ 3. 1.5 cm
✗ 4. 4 cm

Question ID : **9623407590**
Option 1 ID : **96234030359**
Option 2 ID : **96234030357**
Option 3 ID : **96234030358**
Option 4 ID : **96234030360**
Status : **Answered**
Chosen Option : **3**

Q.13 A pipe normally takes 4 min to fill a bucket. Due to a hole in the bucket, it takes 6 min. In how much time will the hole empty the full bucket?

Ans
✗ 1. 8 min
✗ 2. 10 min
✓ 3. 12 min
✗ 4. 15 min

Question ID : **9623407593**
Option 1 ID : **96234030369**
Option 2 ID : **96234030371**
Option 3 ID : **96234030370**
Option 4 ID : **96234030372**
Status : **Marked For Review**
Chosen Option : **3**

Q.14 Work done will be maximum when the angle between the direction of force and the direction of displacement is

Ans
✗ 1. 45°
✓ 2. 0°
✗ 3. 90°
✗ 4. 60°

Question ID : **9623407539**
Option 1 ID : **96234030154**
Option 2 ID : **96234030155**
Option 3 ID : **96234030153**
Option 4 ID : **96234030156**
Status : **Answered**
Chosen Option : **2**

Q.15 Copper expands about _____ times more than glass for the same rise in the temperature.

Ans
✗ 1. four

EAD Educational Group

✗ 2. three

✓ 3. five

✗ 4. six

Question ID : **9623407553**
Option 1 ID : **96234030209**
Option 2 ID : **96234030210**
Option 3 ID : **96234030211**
Option 4 ID : **96234030212**
Status : **Not Attempted and Marked For Review**
Chosen Option : **--**

Q.16 U, V, W and X are sitting around a round table. V is sitting next to X. W is facing V. U is to the right of W. Which statement is false?

Ans

✓ 1. X is to the left of V

✗ 2. V is between U and X

✗ 3. X is between W and V

✗ 4. V is to the right of U

Question ID : **9623407621**
Option 1 ID : **96234030484**
Option 2 ID : **96234030483**
Option 3 ID : **96234030482**
Option 4 ID : **96234030481**
Status : **Answered**
Chosen Option : **1**

Q.17 If 138.21 + 146.24 + 213.82 – 1523.28 = x –1267.27 then x=

Ans

✗ 1. 248.36

✓ 2. 242.26

✗ 3. 252.36

✗ 4. 239.26

Question ID : **9623407578**
Option 1 ID : **96234030311**
Option 2 ID : **96234030310**
Option 3 ID : **96234030312**
Option 4 ID : **96234030309**
Status : **Answered**
Chosen Option : **2**

Q.18 B and C can do a certain work in 35 days, while A, B & C can do the same work in 17.5 days. In how many days can A do the same work alone?

Ans

✓ 1. 35 days

✗ 2. 36.33 days

✗ 3. 33.67 days

✗ 4. 32.5 days

Question ID : **9623407599**

EAD Educational Group

Option 1 ID : **96234030395**
Option 2 ID : **96234030396**
Option 3 ID : **96234030394**
Option 4 ID : **96234030393**
Status : **Answered**
Chosen Option : **1**

Q.19 Read the question below followed by two statements. Based on the information, select the option that applies.

Question: How many points did A earn in the game?
Statements:
I) A won 6 times and lost 12 times.
II) Every game lost is a loss of 5 points.

Ans
✔ 1. Neither Statement I nor II is sufficient to answer the question
✘ 2. Either Statement I or II is sufficient to answer the question
✘ 3. Statement II alone is sufficient while I alone is not sufficient to answer the question
✘ 4. Statement I alone is sufficient while II alone is not sufficient to answer the question

Question ID : **9623407615**
Option 1 ID : **96234030460**
Option 2 ID : **96234030459**
Option 3 ID : **96234030458**
Option 4 ID : **96234030457**
Status : **Answered**
Chosen Option : **1**

Q.20 Given below is a statement followed by two conclusions numbered I and II. You have to assume everything in the statement to be true, then consider the two conclusions together and decide which of them logically follow(s) beyond a reasonable doubt from the information given in the statement.

Statement: A doctor doubled his fees.

Conclusion I: His revenue doubled, so the number of patients have remained the same.
Conclusion II: His revenue decreased, so the number of patients has fallen by more than half.

Ans
✘ 1. Neither I nor II follows
✘ 2. Only conclusion I follows
✔ 3. Both conclusions I and II follow
✘ 4. Only conclusion II follows

Question ID : **9623407616**
Option 1 ID : **96234030464**
Option 2 ID : **96234030461**
Option 3 ID : **96234030463**
Option 4 ID : **96234030462**
Status : **Answered**
Chosen Option : **4**

Q.21 If E % F means E is the brother of F, E & F means E is the sister of F and E $ F means E is the daughter of B, then what does P % Q & R $ S mean?

Ans
✘ 1. S is the son of P

EAD Educational Group

✗ 2. P is the daughter of S

✗ 3. S is the daughter of P

✓ 4. P is the son of S

Question ID : **9623407609**
Option 1 ID : **96234030434**
Option 2 ID : **96234030433**
Option 3 ID : **96234030435**
Option 4 ID : **96234030436**
Status : **Answered**
Chosen Option : **4**

Q.22 Which statement with regard to Class 2 lever is true?

Ans

✗ 1. The mechanical advantage is always less than 1

✗ 2. The effort is between the load and the fulcrum

✓ 3. The load is in between the effort and the fulcrum

✗ 4. The fulcrum is near the effort

Question ID : **9623407559**
Option 1 ID : **96234030236**
Option 2 ID : **96234030233**
Option 3 ID : **96234030235**
Option 4 ID : **96234030234**
Status : **Answered**
Chosen Option : **3**

Q.23 Alexander Fleming is best known for the discovery of:

Ans

✗ 1. X rays

✓ 2. Penicillin

✗ 3. Proton

✗ 4. Bacteria

Question ID : **9623407530**
Option 1 ID : **96234030120**
Option 2 ID : **96234030117**
Option 3 ID : **96234030119**
Option 4 ID : **96234030118**
Status : **Answered**
Chosen Option : **2**

Q.24 The abbreviation SR marked on an engineering drawing stands for:

Ans

✗ 1. Screw Runner

✗ 2. Surface Relief

✗ 3. Sectional Recess

✓ 4. Spherical Radius

Question ID : **9623407550**

EAD Educational Group

Option 1 ID : **96234030198**
Option 2 ID : **96234030200**
Option 3 ID : **96234030199**
Option 4 ID : **96234030197**
Status : **Not Attempted and Marked For Review**
Chosen Option : **--**

Q.25 What is the area of the rectangle whose diagonal is 17 cm and breadth is 8 cm?

Ans
✔ 1. 120 cm^2
✘ 2. 125 cm^2
✘ 3. 128 cm^2
✘ 4. 136 cm^2

Question ID : **9623407583**
Option 1 ID : **96234030332**
Option 2 ID : **96234030331**
Option 3 ID : **96234030330**
Option 4 ID : **96234030329**
Status : **Marked For Review**
Chosen Option : **1**

Q.26 Three resistors, 9 Ω, 9 Ω and X Ω, are connected in parallel. Total resistance of this parallel combination is 3 Ω. Find the unknown resistance X Ω.

Ans
✘ 1. 12 Ω
✘ 2. 6 Ω
✘ 3. 3 Ω
✔ 4. 9 Ω

Question ID : **9623407575**
Option 1 ID : **96234030300**
Option 2 ID : **96234030298**
Option 3 ID : **96234030297**
Option 4 ID : **96234030299**
Status : **Answered**
Chosen Option : **4**

Q.27 X had 60 coins, out of which 1/2 were Indian coins and 1/6 were US coins. How many other coins did he have?

Ans
✘ 1. 18
✘ 2. 24
✘ 3. 21
✔ 4. 20

Question ID : **9623407581**
Option 1 ID : **96234030321**
Option 2 ID : **96234030324**
Option 3 ID : **96234030323**
Option 4 ID : **96234030322**
Status : **Answered**
Chosen Option : **4**

EAD Educational Group

Q.28 Two workers K and L start walking from the same point. K walks 5 km North, then turns right and walks 2 km. Meanwhile, L walks 3 km West, then turns South and walks 4 km. Finally L turns left and walks 5 km. Where is K with respect to L?

Ans
✗ 1. K is 9 km South of L
✓ 2. K is 9 km North of L
✗ 3. K is 1 km South of L
✗ 4. K is 1 km North of L

Question ID : **9623407625**
Option 1 ID : **96234030497**
Option 2 ID : **96234030499**
Option 3 ID : **96234030500**
Option 4 ID : **96234030498**
Status : **Answered**
Chosen Option : **2**

Q.29 How much will a sum of ₹ 2500, invested at a compound interest, amount to in 1 year at 4% interest rate, interest compounded half-yearly?

Ans
✓ 1. ₹ 2601
✗ 2. ₹ 2600
✗ 3. ₹ 2610
✗ 4. ₹ 2656

Question ID : **9623407587**
Option 1 ID : **96234030347**
Option 2 ID : **96234030346**
Option 3 ID : **96234030348**
Option 4 ID : **96234030345**
Status : **Answered**
Chosen Option : **1**

Q.30 Select the number that is related to the third number in the same way as the second number is related to the first number.

-13/11 : 11/13 :: 7/5 : ?

Ans
✗ 1. -13/7
✓ 2. -5/7
✗ 3. 11/7
✗ 4. 5/7

Question ID : **9623407602**
Option 1 ID : **96234030408**
Option 2 ID : **96234030407**
Option 3 ID : **96234030406**
Option 4 ID : **96234030405**
Status : **Answered**
Chosen Option : **2**

Q.31 The rate of change of velocity of an object is constant. Its average velocity is:

Ans
✓ 1. half of the sum of the initial and final velocity
✗ 2. the sum of the initial and final velocity

EAD Educational Group

3. the product of the initial and final velocity

4. half of the difference of the final and initial velocity

Question ID : **9623407569**
Option 1 ID : **96234030274**
Option 2 ID : **96234030273**
Option 3 ID : **96234030275**
Option 4 ID : **96234030276**
Status : **Marked For Review**
Chosen Option : **4**

Q.32 What is the approximate percentage of India's population as a proportion of the world population as of 2018?

Ans

1. 8%
2. 10%
3. 18%
4. 12%

Question ID : **9623407526**
Option 1 ID : **96234030103**
Option 2 ID : **96234030102**
Option 3 ID : **96234030101**
Option 4 ID : **96234030104**
Status : **Answered**
Chosen Option : **1**

Q.33 A wire carries a steady current of 0.2 A for a period of 10 s. The total charge that passes through the wire in this time interval is:

Ans

1. 2.0 C
2. 20 C
3. 0.02 C
4. 50 C

Question ID : **9623407571**
Option 1 ID : **96234030282**
Option 2 ID : **96234030283**
Option 3 ID : **96234030284**
Option 4 ID : **96234030281**
Status : **Answered**
Chosen Option : **1**

Q.34 Water has the maximum density at _____ °C.

Ans

1. 4
2. 22
3. 2
4. 0

Question ID : **9623407555**
Option 1 ID : **96234030218**
Option 2 ID : **96234030220**
Option 3 ID : **96234030217**

EAD Educational Group

Option 4 ID : **96234030219**
Status : **Answered**
Chosen Option : **1**

Q.35 95 °F = _____ °C

Ans
✗ 1. 45
✗ 2. 25
✗ 3. 15
✓ 4. 35

Question ID : **9623407552**
Option 1 ID : **96234030208**
Option 2 ID : **96234030206**
Option 3 ID : **96234030205**
Option 4 ID : **96234030207**
Status : **Answered**
Chosen Option : **4**

Q.36 What is the side of a cube if its lateral surface area is 324 sq cm?

Ans
✓ 1. 9 cm
✗ 2. 11 cm
✗ 3. 10 cm
✗ 4. 8 cm

Question ID : **9623407584**
Option 1 ID : **96234030334**
Option 2 ID : **96234030336**
Option 3 ID : **96234030335**
Option 4 ID : **96234030333**
Status : **Answered**
Chosen Option : **1**

Q.37

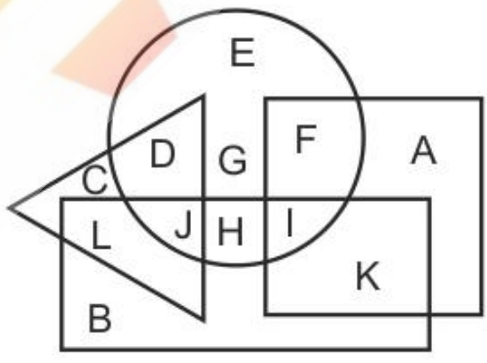

In the following figure, square represents Nurses, triangle represents cyclists, circle represents bachelors and rectangle represents Americans. Which set of letters represents Americans who are bachelors?

Ans
✗ 1. IK

EAD Educational Group

✔ 2. JHI

✘ 3. DGF

✘ 4. LJ

Question ID : **9623407613**
Option 1 ID : **96234030449**
Option 2 ID : **96234030451**
Option 3 ID : **96234030452**
Option 4 ID : **96234030450**
Status : **Answered**
Chosen Option : **2**

Q.38 The electric current flowing through a metallic wire is directly proportional to the potential difference V across its ends, provided its _____ .remains the same.

Ans

✔ 1. temperature

✘ 2. charge

✘ 3. voltage

✘ 4. energy

Question ID : **9623407573**
Option 1 ID : **96234030290**
Option 2 ID : **96234030289**
Option 3 ID : **96234030291**
Option 4 ID : **96234030292**
Status : **Answered**
Chosen Option : **1**

Q.39 Point A divides a line segment BC in the ratio 2 : 1. Co-ordinates of B are (3, -4) and C are (0, 5). What are the co-ordinates of point A?

Ans

✘ 1. (-2, 1)

✘ 2. (-1, 2)

✘ 3. (2, 1)

✔ 4. (1, 2)

Question ID : **9623407589**
Option 1 ID : **96234030356**
Option 2 ID : **96234030354**
Option 3 ID : **96234030355**
Option 4 ID : **96234030353**
Status : **Answered**
Chosen Option : **3**

Q.40 The actual weight of a person is determined by his:

Ans

✘ 1. Mass

✘ 2. Mass and width

✔ 3. Mass and the acceleration due to gravity

✘ 4. Mass and height

EAD Educational Group

Question ID : **9623407541**
Option 1 ID : **96234030162**
Option 2 ID : **96234030161**
Option 3 ID : **96234030164**
Option 4 ID : **96234030163**
Status : **Marked For Review**
Chosen Option : **3**

Q.41 In a Class 3 lever, the effort and load move:

Ans
✗ 1. In the opposite direction
✓ 2. In the same direction
✗ 3. In the perpendicular direction
✗ 4. Depending on the load

Question ID : **9623407562**
Option 1 ID : **96234030246**
Option 2 ID : **96234030245**
Option 3 ID : **96234030248**
Option 4 ID : **96234030247**
Status : **Answered**
Chosen Option : **1**

Q.42 According to National AIDS Control Organisation, almost 50% of new HIV infections are taking place in the age group of:

Ans
✓ 1. 15 - 24 years
✗ 2. 32 - 40 years
✗ 3. 24 - 32 years
✗ 4. 40 - 60 years

Question ID : **9623407556**
Option 1 ID : **96234030224**
Option 2 ID : **96234030221**
Option 3 ID : **96234030222**
Option 4 ID : **96234030223**
Status : **Marked For Review**
Chosen Option : **3**

Q.43 The sum of the present ages of a father and his son is 60 years. 5 years from now, the ratio of their ages will be 5 : 2. What is the current age of the son?

Ans
✗ 1. 20 years
✗ 2. 25 years
✗ 3. 10 years
✓ 4. 15 years

Question ID : **9623407600**
Option 1 ID : **96234030399**
Option 2 ID : **96234030400**
Option 3 ID : **96234030397**
Option 4 ID : **96234030398**
Status : **Answered**

EAD Educational Group

Chosen Option : **1**

Q.44 An object starts moving from rest, with constant acceleration. Its velocity is:

Ans
1. inversely proportional to time square ✗
2. directly proportional to time ✓
3. inversely proportional to time ✗
4. directly proportional to time square ✗

Question ID : **9623407570**
Option 1 ID : **96234030280**
Option 2 ID : **96234030277**
Option 3 ID : **96234030278**
Option 4 ID : **96234030279**
Status : **Answered**
Chosen Option : **2**

Q.45 A _____ is a curve generated by a point fixed to a circle, within or outside its circumference, as the circle rolls along a straight line.

Ans
1. Hurwitz ✗
2. Fermat ✗
3. Hyperelliptic ✗
4. Trochoid ✓

Question ID : **9623407546**
Option 1 ID : **96234030181**
Option 2 ID : **96234030183**
Option 3 ID : **96234030182**
Option 4 ID : **96234030184**
Status : **Answered**
Chosen Option : **4**

Q.46 The boiling and freezing points of water are exactly _____ degrees apart on the Fahrenheit scale.

Ans
1. 50 ✗
2. 273 ✗
3. 180 ✓
4. 100 ✗

Question ID : **9623407536**
Option 1 ID : **96234030141**
Option 2 ID : **96234030144**
Option 3 ID : **96234030143**
Option 4 ID : **96234030142**
Status : **Answered**
Chosen Option : **3**

Q.47 If the total energy of the reactants is more than the products of the reaction, heat is released and the reaction is said to be a/an _____ reaction.

Ans
1. endothermic ✗

EAD Educational Group

✗ 2. potential

✗ 3. work

✓ 4. exothermic

Question ID : **9623407540**
Option 1 ID : **96234030158**
Option 2 ID : **96234030160**
Option 3 ID : **96234030159**
Option 4 ID : **96234030157**
Status : **Answered**
Chosen Option : **4**

Q.48 The duplicate ratio of 4 : 5 is:

Ans

✗ 1. 4 : 5

✗ 2. 5 : 4

✓ 3. 16 : 25

✗ 4. 64 : 125

Question ID : **9623407595**
Option 1 ID : **96234030378**
Option 2 ID : **96234030377**
Option 3 ID : **96234030379**
Option 4 ID : **96234030380**
Status : **Answered**
Chosen Option : **3**

Q.49 The compound interest on a certain sum of money for 2 years at 10% per annum is ₹ 420. What would be the simple interest on the same sum for the same period and the same rate?

Ans

✗ 1. ₹ 350

✗ 2. ₹ 380

✓ 3. ₹ 400

✗ 4. ₹ 375

Question ID : **9623407586**
Option 1 ID : **96234030341**
Option 2 ID : **96234030344**
Option 3 ID : **96234030343**
Option 4 ID : **96234030342**
Status : **Answered**
Chosen Option : **3**

Q.50 Al-Haram Mosque is the largest mosque in the world. It is situated in:

Ans

✗ 1. Batna

✗ 2. Medina

✗ 3. Jerusalem

✓ 4. Mecca

Question ID : **9623407531**
Option 1 ID : **96234030124**
Option 2 ID : **96234030121**

EAD Educational Group

Option 3 ID : **96234030122**
Option 4 ID : **96234030123**
Status : **Marked For Review**
Chosen Option : **3**

Q.51 In a certain code language, '÷' represents 'x', '-' represents '÷', 'x' represents '+' and '+' represents '-'. Find out the answer to the following expression in that code language.

8 – 4 x 2 + 6 = ?

Ans
✗ 1. 10
✗ 2. 12
✓ 3. 20
✗ 4. 18

Question ID : **9623407607**
Option 1 ID : **96234030426**
Option 2 ID : **96234030425**
Option 3 ID : **96234030427**
Option 4 ID : **96234030428**
Status : **Answered**
Chosen Option : **3**

Q.52 Which statement with regard to Class 3 lever is true?

Ans
✗ 1. The fulcrum is between the load and the effort
✓ 2. The effort is between the load and the fulcrum
✗ 3. The fulcrum is near the effort
✗ 4. The load is in between the effort and the fulcrum

Question ID : **9623407560**
Option 1 ID : **96234030240**
Option 2 ID : **96234030237**
Option 3 ID : **96234030238**
Option 4 ID : **96234030239**
Status : **Answered**
Chosen Option : **2**

Q.53 Two resistors, one of 12 Ω and the other of 24 Ω, are connected in parallel. This combination is connected in series with a 22 Ω resistor and a 12 V battery. The current in 24 Ω resistor is:

Ans
✗ 1. (4/15) A
✓ 2. (2/15) A
✗ 3. (6/15) A
✗ 4. (8/15) A

Question ID : **9623407566**
Option 1 ID : **96234030262**
Option 2 ID : **96234030261**
Option 3 ID : **96234030263**
Option 4 ID : **96234030264**
Status : **Answered**
Chosen Option : **1**

EAD Educational Group

Q.54 A statement is given followed by some conclusions as part of the options. Select the conclusion that logically follows the statement.

Statement: Polio vaccines given to children below 5 years of age reduceinstances of polio in the vaccinated children.

Ans

✗ 1. All children who are vaccinated will never get polio.

✗ 2. If the cost of the vaccination is more than the cost of treatment, then the vaccination should be suspended.

✓ 3. Some children get polio despite getting polio vaccines.

✗ 4. Some children may get polio via vaccinations.

Question ID : **9623407617**
Option 1 ID : **96234030468**
Option 2 ID : **96234030466**
Option 3 ID : **96234030465**
Option 4 ID : **96234030467**
Status : **Answered**
Chosen Option : **3**

Q.55 An object starts from rest at x=0 m and t =0 s. It moves with constant acceleration of 3 m/s^2 along x axis. What is its average velocity between time 4 s and 8 s?

Ans

✗ 1. 6 m/s

✓ 2. 18 m/s

✗ 3. 3 m/s

✗ 4. 12 m/s

Question ID : **9623407563**
Option 1 ID : **96234030250**
Option 2 ID : **96234030252**
Option 3 ID : **96234030249**
Option 4 ID : **96234030251**
Status : **Answered**
Chosen Option : **4**

Q.56 Which two mathematical symbols need to be interchanged to correct the below equation?

9 + 3 x 2 – 8 ÷ 4 = 8

Ans

✗ 1. ÷ and +

✗ 2. ÷ and x

✓ 3. x and -

✗ 4. + and x

Question ID : **9623407608**
Option 1 ID : **96234030430**
Option 2 ID : **96234030429**
Option 3 ID : **96234030432**
Option 4 ID : **96234030431**
Status : **Answered**
Chosen Option : **3**

Q.57 How much work is done in moving a charge of 10 C across two points having a potential difference 20 V?

EAD Educational Group

Ans
1. 10 J
2. 2 J
3. 200 J
4. 0.5 J

Question ID : **9623407572**
Option 1 ID : **96234030288**
Option 2 ID : **96234030286**
Option 3 ID : **96234030285**
Option 4 ID : **96234030287**
Status : **Marked For Review**
Chosen Option : **2**

Q.58 Which mountain has the highest elevation in the African continent?

Ans
1. Mt. Kosciusko
2. Mt. Elbrus
3. Mt. Everest
4. Mt. Kilimanjaro

Question ID : **9623407529**
Option 1 ID : **96234030115**
Option 2 ID : **96234030116**
Option 3 ID : **96234030113**
Option 4 ID : **96234030114**
Status : **Answered**
Chosen Option : **4**

Q.59 What is the value of √735/√375?

Ans
1. 13/5
2. 5/7
3. 7/5
4. 5/13

Question ID : **9623407598**
Option 1 ID : **96234030391**
Option 2 ID : **96234030389**
Option 3 ID : **96234030390**
Option 4 ID : **96234030392**
Status : **Answered**
Chosen Option : **3**

Q.60 The geometric mean of 9 and 81 is:

Ans
1. 21
2. 24
3. 27
4. 30

Question ID : **9623407597**

EAD Educational Group

Option 1 ID : **96234030385**
Option 2 ID : **96234030386**
Option 3 ID : **96234030387**
Option 4 ID : **96234030388**
Status : **Answered**
Chosen Option : **3**

Q.61 An article, whose marked price is ₹ 100, was bought at a discount of 10%. At what price should it be sold to have a profit of 25%?

Ans
✗ 1. ₹ 105
✗ 2. ₹ 110
✗ 3. ₹ 107.5
✓ 4. ₹ 112.50

Question ID : **9623407580**
Option 1 ID : **96234030317**
Option 2 ID : **96234030319**
Option 3 ID : **96234030318**
Option 4 ID : **96234030320**
Status : **Answered**
Chosen Option : **4**

Q.62 An obtuse angle is:

Ans
✗ 1. Equal to 45°
✗ 2. Less than 90°
✓ 3. Greater than 90°
✗ 4. Equal to 90°

Question ID : **9623407548**
Option 1 ID : **96234030192**
Option 2 ID : **96234030189**
Option 3 ID : **96234030191**
Option 4 ID : **96234030190**
Status : **Answered**
Chosen Option : **3**

Q.63 In the question, two statements are given, followed by two conclusions I and II. You have to consider the statements to be true even if it seems to be at variance from commonly known facts. You have to decide which of the given conclusions, if any, follow(s) from the given statements.

Statement 1 : No ties are bows.
Statement 2 : All bows are silk.

Conclusion I : Some ties are silk.
Conclusion II : Some silk are bows.

Ans
✗ 1. Only conclusion I follows
✗ 2. Neither I nor II follows
✗ 3. Both I and II follow
✓ 4. Only conclusion II follows

Question ID : **9623407611**

EAD Educational Group

Option 1 ID : **96234030441**
Option 2 ID : **96234030444**
Option 3 ID : **96234030443**
Option 4 ID : **96234030442**
Status : **Answered**
Chosen Option : **4**

Q.64 Where is the headquarters of the World Wide Fund for Nature?

Ans
✗ 1. Germany
✓ 2. Switzerland
✗ 3. France
✗ 4. Austria

Question ID : **9623407535**
Option 1 ID : **96234030139**
Option 2 ID : **96234030137**
Option 3 ID : **96234030138**
Option 4 ID : **96234030140**
Status : **Answered**
Chosen Option : **2**

Q.65 Consider a planet whose mass and radius both are one half to that of Earth. An object of weight W on Earth will weigh _____ on that planet.

Ans
✗ 1. W/4
✗ 2. W
✗ 3. W/2
✓ 4. 2W

Question ID : **9623407544**
Option 1 ID : **96234030173**
Option 2 ID : **96234030175**
Option 3 ID : **96234030174**
Option 4 ID : **96234030176**
Status : **Answered**
Chosen Option : **1**

Q.66 Choose the figure that is different from the rest.

Ans
✓ 1. 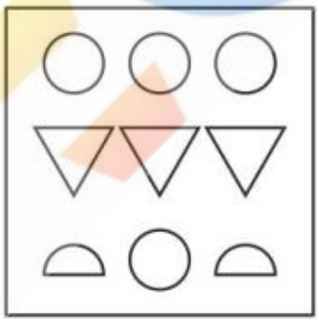

EAD Educational Group

✗ 2. 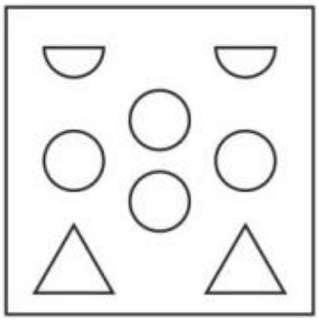

✗ 3. 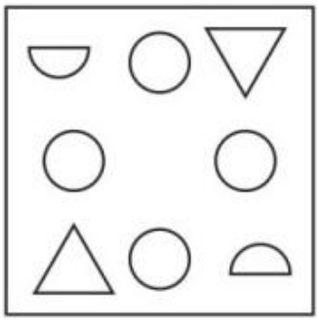

✗ 4. 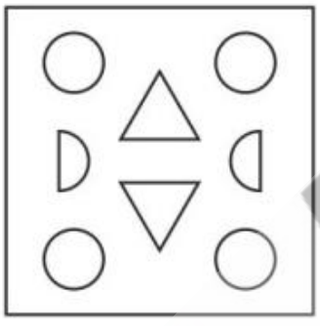

Question ID : **9623407623**
Option 1 ID : **96234030491**
Option 2 ID : **96234030492**
Option 3 ID : **96234030490**
Option 4 ID : **96234030489**
Status : **Answered**
Chosen Option : **3**

Q.67 A girl of weight 440 N climbs up a rope through a height of 7 m in 20 s. The power expended by the girl is:

Ans
✗ 1. 154 W
✓ 2. 15.4 W
✗ 3. 72 W
✗ 4. 36 W

Question ID : **9623407537**
Option 1 ID : **96234030148**
Option 2 ID : **96234030145**
Option 3 ID : **96234030147**
Option 4 ID : **96234030146**
Status : **Answered**

EAD Educational Group

Chosen Option : **1**

Q.68 Δ ABC is right angled at A. If $\angle C = 30^0$, then sec B =

Ans
✔ 1. 2
✘ 2. $1/\sqrt{2}$
✘ 3. 0.50
✘ 4. $\sqrt{2}$

Question ID : **9623407591**
Option 1 ID : **96234030362**
Option 2 ID : **96234030363**
Option 3 ID : **96234030361**
Option 4 ID : **96234030364**
Status : **Answered**
Chosen Option : **1**

Q.69 A piece of programming code inserted into another program to cause damage is called:

Ans
✘ 1. Viral
✔ 2. Virus
✘ 3. Malware
✘ 4. Spam

Question ID : **9623407558**
Option 1 ID : **96234030229**
Option 2 ID : **96234030230**
Option 3 ID : **96234030231**
Option 4 ID : **96234030232**
Status : **Answered**
Chosen Option : **2**

Q.70 A fishing boat sails 9 km South in still water. It then turns East and sails 8 km, turns North and sails 9 km, then turns to its right and sails 12 km. Where is the boat now with reference to its starting position?

Ans
✘ 1. 4 km East
✘ 2. 4 km West
✘ 3. 20 km West
✔ 4. 20 km East

Question ID : **9623407624**
Option 1 ID : **96234030494**
Option 2 ID : **96234030495**
Option 3 ID : **96234030493**
Option 4 ID : **96234030496**
Status : **Answered**
Chosen Option : **4**

Q.71 A file, which is to archive and compress them into one file of smaller size using a program is called as _____.

Ans
✘ 1. SSL
✔ 2. ZIP

EAD Educational Group

3. SEO
4. SAAS

Question ID : **9623407557**
Option 1 ID : **96234030226**
Option 2 ID : **96234030227**
Option 3 ID : **96234030228**
Option 4 ID : **96234030225**
Status : **Answered**
Chosen Option : **2**

Q.72 If a six digit number 738A6A is divisible by 11 and a three digit number 68X is divisible by 9, then the value of (A+X) is:

Ans
1. 13
2. 12
3. 11
4. 15

Question ID : **9623407576**
Option 1 ID : **96234030303**
Option 2 ID : **96234030302**
Option 3 ID : **96234030301**
Option 4 ID : **96234030304**
Status : **Answered**
Chosen Option : **1**

Q.73 _____ curve is a curve traced by the free end of a thread unwound from a circle or a polygon in such a way that the thread is always tight and tangential to the circle or side of the polygon.

Ans
1. A logarithmic
2. A sinusoidal
3. An exponential
4. An involute

Question ID : **9623407547**
Option 1 ID : **96234030185**
Option 2 ID : **96234030187**
Option 3 ID : **96234030188**
Option 4 ID : **96234030186**
Status : **Not Answered**
Chosen Option : **--**

Q.74 If an object has a mass of 100 kg on Earth, what would be its mass on the Moon?

Ans
1. 0 kg
2. 100 kg
3. 16.7 kg
4. 980 kg

Question ID : **9623407542**
Option 1 ID : **96234030168**
Option 2 ID : **96234030166**

EAD Educational Group

Option 3 ID : **96234030167**
Option 4 ID : **96234030165**
Status : **Answered**
Chosen Option : **2**

Q.75 18% of 90% of 500 = ?

Ans
1. 79
2. 81 ✔
3. 78
4. 80

Question ID : **9623407596**
Option 1 ID : **96234030382**
Option 2 ID : **96234030384**
Option 3 ID : **96234030381**
Option 4 ID : **96234030383**
Status : **Answered**
Chosen Option : **2**

Q.76 A regular dodecahedron has twelve identical _____ faces.

Ans
1. hexagonal
2. quadrilateral
3. triangular
4. pentagonal ✔

Question ID : **9623407549**
Option 1 ID : **96234030196**
Option 2 ID : **96234030195**
Option 3 ID : **96234030193**
Option 4 ID : **96234030194**
Status : **Marked For Review**
Chosen Option : **3**

Q.77 An airplane flies at the speed of 1080 kmph. How much distance does it cover in a flight of 5 s?

Ans
1. 1625 m
2. 1500 m ✔
3. 1350 m
4. 1250 m

Question ID : **9623407585**
Option 1 ID : **96234030340**
Option 2 ID : **96234030339**
Option 3 ID : **96234030338**
Option 4 ID : **96234030337**
Status : **Answered**
Chosen Option : **2**

Q.78 "Gudi Padwa" is an auspicious day that marks the beginning of the traditional new year for Marathi Hindus. Which Hindu month is it celebrated in?

EAD Educational Group

Ans
✔ 1. Chaitra
✘ 2. Vaisakha
✘ 3. Bhadra
✘ 4. Shravana

Question ID : **9623407528**
Option 1 ID : **96234030110**
Option 2 ID : **96234030109**
Option 3 ID : **96234030112**
Option 4 ID : **96234030111**
Status : **Answered**
Chosen Option : **2**

Q.79 A concrete wall of thickness 15 cm has inside temperature 25°C and outside temperature 5°C. The rate of heat loss through per square metre of the wall (thermal conductivity 0.81 J/(s m K)) is:

Ans
✔ 1. 120 J/s
✘ 2. 54 J/s
✘ 3. 163 J/s
✘ 4. 108 J/s

Question ID : **9623407565**
Option 1 ID : **96234030259**
Option 2 ID : **96234030257**
Option 3 ID : **96234030260**
Option 4 ID : **96234030258**
Status : **Not Attempted and Marked For Review**
Chosen Option : **--**

Q.80 Who was the first Indian to receive a Nobel Prize?

Ans
✘ 1. Mother Teresa
✘ 2. Amartya Sen
✔ 3. Rabindranath Tagore
✘ 4. C V Raman

Question ID : **9623407532**
Option 1 ID : **96234030126**
Option 2 ID : **96234030128**
Option 3 ID : **96234030125**
Option 4 ID : **96234030127**
Status : **Answered**
Chosen Option : **3**

Q.81 A series is given, with one number missing. Choose the correct alternative from the given ones that will complete the series.

4.6, 5.2, 5.8, ?, 7, 7.6

Ans
✔ 1. 6.4
✘ 2. 7.2
✘ 3. 6.8

EAD Educational Group

✗ 4. 6.2

Question ID : **9623407604**
Option 1 ID : **96234030415**
Option 2 ID : **96234030416**
Option 3 ID : **96234030414**
Option 4 ID : **96234030413**
Status : **Answered**
Chosen Option : **1**

Q.82 An article was sold for ₹ 14000. Had a discount of 10% was offered, a profit of 5% would have been made. What is the cost price?

Ans
✓ 1. ₹ 12000
✗ 2. ₹ 12600
✗ 3. ₹ 11500
✗ 4. ₹ 12500

Question ID : **9623407579**
Option 1 ID : **96234030314**
Option 2 ID : **96234030316**
Option 3 ID : **96234030313**
Option 4 ID : **96234030315**
Status : **Not Answered**
Chosen Option : **--**

Q.83 In a certain code language, 286 means 'egg is white', 586 means 'milk is white' and 524 means 'egg or milk'. Find the code for 'or'.

Ans
✓ 1. 4
✗ 2. 5
✗ 3. 6
✗ 4. 2

Question ID : **9623407605**
Option 1 ID : **96234030417**
Option 2 ID : **96234030419**
Option 3 ID : **96234030420**
Option 4 ID : **96234030418**
Status : **Answered**
Chosen Option : **1**

Q.84

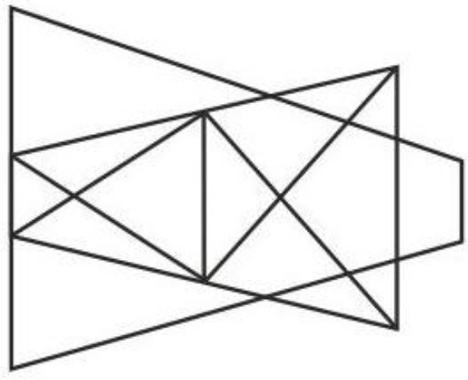

EAD Educational Group

What is the minimum number of lines required to make the given image?

Ans
✔ 1. 12
✘ 2. 10
✘ 3. 11
✘ 4. 9

Question ID : **9623407620**
Option 1 ID : **96234030479**
Option 2 ID : **96234030478**
Option 3 ID : **96234030480**
Option 4 ID : **96234030477**
Status : **Not Attempted and Marked For Review**
Chosen Option : **--**

Q.85 A cylindrical wire of length L and radius r has a resistance R. The resistance of another wire of the same material but of twice its length and one-fourth its radius is:

Ans
✔ 1. 32R
✘ 2. 8R
✘ 3. 16R
✘ 4. R

Question ID : **9623407567**
Option 1 ID : **96234030265**
Option 2 ID : **96234030267**
Option 3 ID : **96234030266**
Option 4 ID : **96234030268**
Status : **Answered**
Chosen Option : **1**

Q.86 What is the angle between the two hands of a clock when the time shown by the clock is 4 hours 15 minutes?

Ans
✘ 1. 32.5 degrees
✘ 2. 30 degrees
✘ 3. 40 degrees

EAD Educational Group

✔ 4. 37.5 degrees

Question ID : **9623407592**
Option 1 ID : **96234030367**
Option 2 ID : **96234030365**
Option 3 ID : **96234030368**
Option 4 ID : **96234030366**
Status : **Not Attempted and Marked For Review**
Chosen Option : **--**

Q.87 Which of these is the top apple producing country of the world?

Ans
✔ 1. China
✘ 2. Poland
✘ 3. United Kingdom
✘ 4. United States

Question ID : **9623407527**
Option 1 ID : **96234030107**
Option 2 ID : **96234030108**
Option 3 ID : **96234030106**
Option 4 ID : **96234030105**
Status : **Not Answered**
Chosen Option : **--**

Q.88 Two taps take 10 min and 15 min, respectively, to fill an empty pool. The first tap was ON for 4 min, after which it stopped working. How much time will the second tap take to fill the pool?

Ans
✘ 1. 12 min
✔ 2. 9 min
✘ 3. 10 min
✘ 4. 8 min

Question ID : **9623407594**
Option 1 ID : **96234030376**
Option 2 ID : **96234030375**
Option 3 ID : **96234030374**
Option 4 ID : **96234030373**
Status : **Answered**
Chosen Option : **2**

Q.89 Find the odd set of letters from the given alternatives.

Ans
✘ 1. WUS
✘ 2. QOM
✔ 3. GIK
✘ 4. ECA

Question ID : **9623407618**
Option 1 ID : **96234030472**
Option 2 ID : **96234030471**
Option 3 ID : **96234030469**
Option 4 ID : **96234030470**

EAD Education Group

Status : **Answered**
Chosen Option : **3**

Q.90 Identify the material having the highest coefficient of volume expansion.

Ans
✗ 1. Iron
✗ 2. Brass
✓ 3. Hard rubber
✗ 4. Mercury

Question ID : **9623407554**
Option 1 ID : **96234030214**
Option 2 ID : **96234030213**
Option 3 ID : **96234030216**
Option 4 ID : **96234030215**
Status : **Answered**
Chosen Option : **4**

Q.91 An object is moving with a speed 100 m/s. Find the distance travelled by this object in one minute.

Ans
✗ 1. 0.6 km
✓ 2. 6 km
✗ 3. 10 km
✗ 4. 100 km

Question ID : **9623407568**
Option 1 ID : **96234030270**
Option 2 ID : **96234030269**
Option 3 ID : **96234030271**
Option 4 ID : **96234030272**
Status : **Answered**
Chosen Option : **1**

Q.92 Four 100-Ω resistors are connected in parallel and this combination is connected across a 100 V supply voltage. Find the power dissipation in each resistor.

Ans
✗ 1. 300 W
✗ 2. 400 W
✓ 3. 100 W
✗ 4. 200 W

Question ID : **9623407574**
Option 1 ID : **96234030295**
Option 2 ID : **96234030296**
Option 3 ID : **96234030293**
Option 4 ID : **96234030294**
Status : **Answered**
Chosen Option : **3**

Q.93 A ball of mass m is dropped from a height H. At height H/3, the ratio of its potential energy (PE) to kinetic energy (KE) is equal to:

Ans
✗ 1. 1/4
✗ 2. 1

EAD Educational Group

3. 1/2

4. 1/3

Question ID : **9623407538**
Option 1 ID : **96234030152**
Option 2 ID : **96234030150**
Option 3 ID : **96234030149**
Option 4 ID : **96234030151**
Status : **Answered**
Chosen Option : **2**

Q.94 When 3^{21684} is divided by 5, the remainder is:

Ans

1. 1

2. 4

3. 2

4. 3

Question ID : **9623407577**
Option 1 ID : **96234030305**
Option 2 ID : **96234030308**
Option 3 ID : **96234030306**
Option 4 ID : **96234030307**
Status : **Answered**
Chosen Option : **4**

Q.95 If $a - b = 5$ and $ab = 24$, then $a^2 + b^2 =$

Ans

1. 1

2. 72

3. 36

4. 73

Question ID : **9623407588**
Option 1 ID : **96234030349**
Option 2 ID : **96234030351**
Option 3 ID : **96234030350**
Option 4 ID : **96234030352**
Status : **Answered**
Chosen Option : **4**

Q.96 If STARCH is coded as QRYPAF, then how will END be coded as?

Ans

1. EDC

2. CLB

3. IHG

4. QPO

Question ID : **9623407606**
Option 1 ID : **96234030422**
Option 2 ID : **96234030421**
Option 3 ID : **96234030423**

EAD Educational Group

Option 4 ID : **96234030424**
Status : **Answered**
Chosen Option : **2**

Q.97 The Ideal-gas equation is _____.

Ans
✔ 1. $PV/T = \mu R$
✘ 2. $PV/T = (1/\mu) R$
✘ 3. $T/PV = \mu R$
✘ 4. $P/VT = \mu R$

Question ID : **9623407551**
Option 1 ID : **96234030201**
Option 2 ID : **96234030203**
Option 3 ID : **96234030204**
Option 4 ID : **96234030202**
Status : **Answered**
Chosen Option : **1**

Q.98 A 50 g block of copper is heated from 20°C to 60°C. How much heat is transferred to the block (specific heat of copper 386 $Jkg^{-1}K^{-1}$) ?

Ans
✘ 1. 320 J
✘ 2. 572 J
✘ 3. 852 J
✔ 4. 772 J

Question ID : **9623407564**
Option 1 ID : **96234030253**
Option 2 ID : **96234030254**
Option 3 ID : **96234030256**
Option 4 ID : **96234030255**
Status : **Answered**
Chosen Option : **4**

Q.99 If I + J means I is the father of J; I - J means I is the son-in-law of J; and I * J means I is the wife of J, then which of the following shows that F is the brother of C, considering that C has only one sibling?

Ans
✘ 1. C - E * D + F
✔ 2. C * D - E + F
✘ 3. C + D - E * F
✘ 4. C + E - D * F

Question ID : **9623407610**
Option 1 ID : **96234030440**
Option 2 ID : **96234030437**
Option 3 ID : **96234030439**
Option 4 ID : **96234030438**
Status : **Not Attempted and Marked For Review**
Chosen Option : **--**

Q.100 What is the least number which, when divided by 5, 6, 8 and 10, leaves a remainder of 2 in each case?

Ans

EAD Educational Group

✗ 1. 128
✓ 2. 122
✗ 3. 162
✗ 4. 118

Question ID : **9623407582**
Option 1 ID : **96234030327**
Option 2 ID : **96234030328**
Option 3 ID : **96234030326**
Option 4 ID : **96234030325**
Status : **Answered**
Chosen Option : **2**

Section : **Electrician**

Q.1 Which is the insulation material used in an electric iron?

Ans
✗ 1. Plastic
✗ 2. Rubber
✗ 3. Silica
✓ 4. Mica

Question ID : **9623407688**
Option 1 ID : **96234030752**
Option 2 ID : **96234030751**
Option 3 ID : **96234030749**
Option 4 ID : **96234030750**
Status : **Answered**
Chosen Option : **4**

Q.2 The protective equipment used to protect equipment against lightning stroke is:

Ans
✗ 1. shunt reactors
✗ 2. circuit breaker
✗ 3. isolator
✓ 4. Lightning arrestor

Question ID : **9623407680**
Option 1 ID : **96234030720**
Option 2 ID : **96234030719**
Option 3 ID : **96234030718**
Option 4 ID : **96234030717**
Status : **Answered**
Chosen Option : **4**

Q.3 The _____ of a motor depends on the loading of the motor.

Ans
✓ 1. power factor
✗ 2. voltage rating
✗ 3. winding

EAD Educational Group

✗ 4. efficiency

Question ID : **9623407649**
Option 1 ID : **96234030594**
Option 2 ID : **96234030593**
Option 3 ID : **96234030595**
Option 4 ID : **96234030596**
Status : **Answered**
Chosen Option : **1**

Q.4

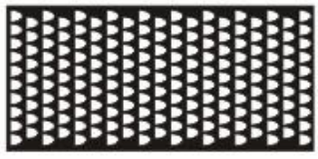

Identify the type of file shown in the below figure.

Ans
✓ 1. RASP cut file
✗ 2. Double cut file
✗ 3. Single cut file
✗ 4. Curved cut file

Question ID : **9623407640**
Option 1 ID : **96234030557**
Option 2 ID : **96234030558**
Option 3 ID : **96234030560**
Option 4 ID : **96234030559**
Status : **Not Answered**
Chosen Option : **--**

Q.5 The protection system of the household circuit that trips if someone receives a shock is:

Ans
✓ 1. ELCB
✗ 2. MCB
✗ 3. HRC fuse
✗ 4. MCCB

Question ID : **9623407687**
Option 1 ID : **96234030747**
Option 2 ID : **96234030746**
Option 3 ID : **96234030748**
Option 4 ID : **96234030745**
Status : **Answered**
Chosen Option : **2**

Q.6 Which of the meters cannot be used in DC circuits?

Ans
✗ 1. Mercury motor meter
✗ 2. Voltmeter
✗ 3. Commutator motor meters
✓ 4. Induction meter

EAD Educational Group

Question ID : **9623407661**
Option 1 ID : **96234030641**
Option 2 ID : **96234030642**
Option 3 ID : **96234030644**
Option 4 ID : **96234030643**
Status : **Answered**
Chosen Option : **1**

Q.7 Resistance can be measured using:

Ans
✗ 1. Voltmeter
✗ 2. Wattmeter
✗ 3. Ammeter
✓ 4. Ohmmeter

Question ID : **9623407633**
Option 1 ID : **96234030530**
Option 2 ID : **96234030529**
Option 3 ID : **96234030531**
Option 4 ID : **96234030532**
Status : **Answered**
Chosen Option : **4**

Q.8 Which part of the motor confirms that it is a DC motor?

Ans
✗ 1. Frame
✓ 2. Commutator
✗ 3. Shaft
✗ 4. Stator

Question ID : **9623407632**
Option 1 ID : **96234030525**
Option 2 ID : **96234030527**
Option 3 ID : **96234030526**
Option 4 ID : **96234030528**
Status : **Answered**
Chosen Option : **2**

Q.9

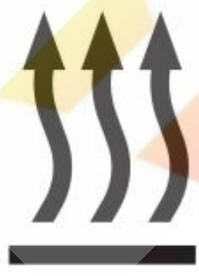

What does the symbol shown below represent?

Ans
✓ 1. Heater
✗ 2. Blower
✗ 3. Fan
✗ 4. Chiller

EAD Educational Group

Question ID : **9623407630**
Option 1 ID : **96234030520**
Option 2 ID : **96234030518**
Option 3 ID : **96234030517**
Option 4 ID : **96234030519**
Status : **Not Answered**
Chosen Option : **--**

Q.10 The current on a high voltage line is measured using:

Ans
✗ 1. Current shunt
✗ 2. Voltage transformer
✗ 3. Load resistor
✓ 4. Current transformer

Question ID : **9623407628**
Option 1 ID : **96234030509**
Option 2 ID : **96234030512**
Option 3 ID : **96234030510**
Option 4 ID : **96234030511**
Status : **Answered**
Chosen Option : **4**

Q.11 In a universal motor, normally the ratio of width of brush to the width of commutator segments is:

Ans
✓ 1. 2 : 1
✗ 2. 1 : 2
✗ 3. 1 : 1
✗ 4. 4 : 1

Question ID : **9623407663**
Option 1 ID : **96234030651**
Option 2 ID : **96234030650**
Option 3 ID : **96234030649**
Option 4 ID : **96234030652**
Status : **Not Answered**
Chosen Option : **--**

Q.12 The minimum clearance distance that equipment should be kept away from power lines is:

Ans
✗ 1. 20 feet
✓ 2. 10 feet
✗ 3. 15 feet
✗ 4. 5 feet

Question ID : **9623407650**
Option 1 ID : **96234030600**
Option 2 ID : **96234030598**
Option 3 ID : **96234030599**
Option 4 ID : **96234030597**
Status : **Not Answered**
Chosen Option : **--**

EAD Educational Group

Q.13 Which among the below is not generally used for distribution systems?

Ans
1. 1 phase ,3 wire system
2. 3 phase, 3 wire system
3. 3 phase, 4 wire system
4. 1 phase ,4 wire system

Question ID : **9623407651**
Option 1 ID : **96234030603**
Option 2 ID : **96234030601**
Option 3 ID : **96234030602**
Option 4 ID : **96234030604**
Status : **Answered**
Chosen Option : **4**

Q.14 In which type of motor a fly wheel is used during heavy loads?

Ans
1. DC Series motor
2. AC series motor
3. DC Shunt motor
4. AC shunt motor

Question ID : **9623407667**
Option 1 ID : **96234030665**
Option 2 ID : **96234030668**
Option 3 ID : **96234030667**
Option 4 ID : **96234030666**
Status : **Answered**
Chosen Option : **1**

Q.15 Latches are _____ circuits.

Ans
1. edge triggered
2. pulse triggered
3. count triggered
4. level triggered

Question ID : **9623407686**
Option 1 ID : **96234030741**
Option 2 ID : **96234030743**
Option 3 ID : **96234030744**
Option 4 ID : **96234030742**
Status : **Answered**
Chosen Option : **2**

Q.16 _____ is unlikely to cause an electric shock while doing electric work.

Ans
1. Wet wood
2. Metal rod

EAD Educational Group

✗ 3. Wet rope

✓ 4. Dry wood

Question ID : **9623407660**
Option 1 ID : **96234030638**
Option 2 ID : **96234030637**
Option 3 ID : **96234030639**
Option 4 ID : **96234030640**
Status : **Answered**
Chosen Option : **1**

Q.17 Which one of the following is a ferromagnetic material?

Ans

✓ 1. Nickel

✗ 2. Lead

✗ 3. Platinum

✗ 4. Copper

Question ID : **9623407698**
Option 1 ID : **96234030790**
Option 2 ID : **96234030792**
Option 3 ID : **96234030789**
Option 4 ID : **96234030791**
Status : **Answered**
Chosen Option : **1**

Q.18 The visor of a halogen flood lamp is made of:

Ans

✗ 1. Mica

✓ 2. Glass

✗ 3. Polycarbonate

✗ 4. Silica

Question ID : **9623407635**
Option 1 ID : **96234030537**
Option 2 ID : **96234030539**
Option 3 ID : **96234030540**
Option 4 ID : **96234030538**
Status : **Not Answered**
Chosen Option : **--**

Q.19 In a delta to star connection of transformer one of the following is true

Ans

✗ 1. used for large HV transformers

✗ 2.

Used for applications where voltages need to be stepped down

✗ 3. line voltage is equal to phase voltage

✓ 4. Used for applications where voltages need to be stepped up

Question ID : **9623407690**

EAD Educational Group

Option 1 ID : **96234030760**
Option 2 ID : **96234030758**
Option 3 ID : **96234030757**
Option 4 ID : **96234030759**
Status : **Answered**
Chosen Option : **3**

Q.20 The direction of force in a current carrying conductor can be determined using:

Ans
✔ 1. Fleming's Left Hand Rule
✘ 2. Faraday's Law
✘ 3. Fleming's Fist Rule
✘ 4. Fleming's Right Hand Rule

Question ID : **9623407644**
Option 1 ID : **96234030574**
Option 2 ID : **96234030576**
Option 3 ID : **96234030575**
Option 4 ID : **96234030573**
Status : **Answered**
Chosen Option : **1**

Q.21 Which is the DC motor whose speed is independent of armature current?

Ans
✘ 1. Series motor
✘ 2. Compound motor
✘ 3. Brush-less motor
✔ 4. Shunt motor

Question ID : **9623407631**
Option 1 ID : **96234030521**
Option 2 ID : **96234030524**
Option 3 ID : **96234030522**
Option 4 ID : **96234030523**
Status : **Answered**
Chosen Option : **3**

Q.22 The type of connection commonly used in low voltage distribution systems is:

Ans
✘ 1. Star / Star
✘ 2. delta / delta
✘ 3. Star / delta
✔ 4. Delta / star

Question ID : **9623407692**
Option 1 ID : **96234030765**
Option 2 ID : **96234030767**
Option 3 ID : **96234030766**
Option 4 ID : **96234030768**
Status : **Not Answered**
Chosen Option : **--**

EAD Educational Group

Q.23 PVC insulated non sheathed single core cables are most preferably used in:

Ans
✔ 1. domestic and industrial wiring
✘ 2. Hazardous locations
✘ 3. Dry locations and underground systems
✘ 4. Wet locations

Question ID : **9623407639**
Option 1 ID : **96234030556**
Option 2 ID : **96234030553**
Option 3 ID : **96234030554**
Option 4 ID : **96234030555**
Status : **Answered**
Chosen Option : **4**

Q.24 What is the type of cell used for building a laptop battery pack?

Ans
✘ 1. Nickel cadmium
✔ 2. Lithium ion
✘ 3. Zinc silver oxide
✘ 4. Lead acid

Question ID : **9623407641**
Option 1 ID : **96234030564**
Option 2 ID : **96234030563**
Option 3 ID : **96234030561**
Option 4 ID : **96234030562**
Status : **Answered**
Chosen Option : **2**

Q.25 Boost charging is the process of charging on _____.

Ans
✘ 1. Low Current for Short time
✔ 2. High Current for a Short time
✘ 3. Low Current for a long time
✘ 4. High Current for a Long Time

Question ID : **9623407642**
Option 1 ID : **96234030568**
Option 2 ID : **96234030566**
Option 3 ID : **96234030565**
Option 4 ID : **96234030567**
Status : **Answered**
Chosen Option : **2**

Q.26 An alternator provides maximum power when the load angle is:

Ans
✘ 1. 180 °
✔ 2. 90 °
✘ 3. 120 °

EAD Educational Group

✗ 4. 45 °

Question ID : **9623407684**
Option 1 ID : **96234030736**
Option 2 ID : **96234030733**
Option 3 ID : **96234030735**
Option 4 ID : **96234030734**
Status : **Answered**
Chosen Option : **2**

Q.27 A star to star transformer works properly when:

Ans
✗ 1. Voltage is high
✗ 2. Load is unbalanced
✗ 3. Current is high
✓ 4. Load is balanced

Question ID : **9623407689**
Option 1 ID : **96234030755**
Option 2 ID : **96234030753**
Option 3 ID : **96234030756**
Option 4 ID : **96234030754**
Status : **Answered**
Chosen Option : **4**

Q.28 Which of the following is an example for non conventional energy resource?

Ans
✗ 1. petrol
✗ 2. diesel
✓ 3. wind
✗ 4. coal

Question ID : **9623407626**
Option 1 ID : **96234030503**
Option 2 ID : **96234030504**
Option 3 ID : **96234030501**
Option 4 ID : **96234030502**
Status : **Answered**
Chosen Option : **3**

Q.29 A three phase star configuration motor has:

Ans
✗ 1. 4 hot wires and 1 neutral wire
✗ 2. 3 hot wires and 1 ground wire
✓ 3. 3 hot, 1 neutral and 1 ground wires
✗ 4. 3 hot wires and 1 neutral wire

Question ID : **9623407695**
Option 1 ID : **96234030780**
Option 2 ID : **96234030779**
Option 3 ID : **96234030777**

EAD Educational Group

Option 4 ID : **96234030778**
Status : **Answered**
Chosen Option : **4**

Q.30 Which among the following is not a passive component?

Ans
✗ 1. capacitor
✗ 2. Resistor
✗ 3. Inductor
✓ 4. Diode

Question ID : **9623407693**
Option 1 ID : **96234030771**
Option 2 ID : **96234030769**
Option 3 ID : **96234030770**
Option 4 ID : **96234030772**
Status : **Answered**
Chosen Option : **4**

Q.31

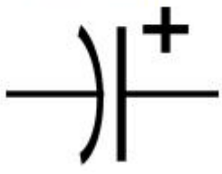

What is represented by the below symbol?

Ans
✗ 1. Battery
✗ 2. Capacitor
✓ 3. capacitor polarized
✗ 4. Resistor

Question ID : **9623407654**
Option 1 ID : **96234030616**
Option 2 ID : **96234030615**
Option 3 ID : **96234030613**
Option 4 ID : **96234030614**
Status : **Answered**
Chosen Option : **3**

Q.32 When a capacitor load is connected, the power factor is:

Ans
✓ 1. Leading
✗ 2. Infinite
✗ 3. Unity
✗ 4. Lagging

Question ID : **9623407674**
Option 1 ID : **96234030693**
Option 2 ID : **96234030696**
Option 3 ID : **96234030695**
Option 4 ID : **96234030694**

EAD Educational Group

Status : **Answered**
Chosen Option : **1**

Q.33 The starter which can be used to reduce the voltage during starting of an induction motor is:

Ans
✗ 1. Star starter
✗ 2. Delta starter
✓ 3. Star Delta starter
✗ 4. Delta Star starter

Question ID : **9623407648**
Option 1 ID : **96234030591**
Option 2 ID : **96234030592**
Option 3 ID : **96234030590**
Option 4 ID : **96234030589**
Status : **Answered**
Chosen Option : **3**

Q.34 What is the use of a static frequency changer in a motor?

Ans
✗ 1. To achieve direction reversal
✓ 2. To achieve speed regulation
✗ 3. To control power factor
✗ 4. To control cooling

Question ID : **9623407668**
Option 1 ID : **96234030671**
Option 2 ID : **96234030672**
Option 3 ID : **96234030669**
Option 4 ID : **96234030670**
Status : **Answered**
Chosen Option : **2**

Q.35 What is the advantage of armored cable?

Ans
✗ 1. It has higher insulation resistance
✗ 2. It can sustain high voltage
✗ 3. It can smoothly travel through gland
✓ 4. It can sustain higher impact

Question ID : **9623407672**
Option 1 ID : **96234030687**
Option 2 ID : **96234030686**
Option 3 ID : **96234030688**
Option 4 ID : **96234030685**
Status : **Answered**
Chosen Option : **1**

Q.36 Which one of the following is not the speed control technique of induction motor?

Ans
✗ 1. frequency control

EAD Educational Group

✗ 2. stator voltage control

✓ 3. stator resistance control

✗ 4. rotor resistance control

Question ID : **9623407679**
Option 1 ID : **96234030716**
Option 2 ID : **96234030715**
Option 3 ID : **96234030714**
Option 4 ID : **96234030713**
Status : **Not Answered**
Chosen Option : **--**

Q.37 If the nominal voltage of a given battery is 1.2 V, what is the type cell of used?

Ans

✗ 1. Lithium ion

✗ 2. Lead acid

✓ 3. Nickel cadmium

✗ 4. Zinc silver oxide

Question ID : **9623407656**
Option 1 ID : **96234030622**
Option 2 ID : **96234030624**
Option 3 ID : **96234030621**
Option 4 ID : **96234030623**
Status : **Answered**
Chosen Option : **2**

Q.38 What is another name for Eddy Currents?

Ans

✓ 1. Foucault Currents

✗ 2. Faculty Currents

✗ 3. Faulty Currents

✗ 4. Berry Currents

Question ID : **9623407645**
Option 1 ID : **96234030579**
Option 2 ID : **96234030578**
Option 3 ID : **96234030577**
Option 4 ID : **96234030580**
Status : **Not Answered**
Chosen Option : **--**

Q.39 What is meant by line voltage?

Ans

✓ 1. The voltage available between any two phases

✗ 2. The voltage available between ground and neutral

✗ 3. The voltage available between phase and neutral

✗ 4. The voltage available between the three phases

EAD Educational Group

Question ID : **9623407699**
Option 1 ID : **96234030794**
Option 2 ID : **96234030796**
Option 3 ID : **96234030795**
Option 4 ID : **96234030793**
Status : **Answered**
Chosen Option : **1**

Q.40 .The number of poles of a three phase induction motor running at 750 rpm with 50Hz frequency is

Ans
✗ 1. 4
✓ 2. 8
✗ 3. 6
✗ 4. 2

Question ID : **9623407647**
Option 1 ID : **96234030586**
Option 2 ID : **96234030587**
Option 3 ID : **96234030588**
Option 4 ID : **96234030585**
Status : **Answered**
Chosen Option : **2**

Q.41 The type of motor commonly used in washing machines and mixers is:

Ans
✗ 1. DC shunt motor
✗ 2. Reluctance motor
✗ 3. synchronous motor
✓ 4. universal motor

Question ID : **9623407658**
Option 1 ID : **96234030629**
Option 2 ID : **96234030632**
Option 3 ID : **96234030630**
Option 4 ID : **96234030631**
Status : **Answered**
Chosen Option : **1**

Q.42 Constant loss in a three phase induction motor is determined by:

Ans
✗ 1. Two watt meter test
✗ 2. Load test
✗ 3. Physical test
✓ 4. No load test

Question ID : **9623407678**
Option 1 ID : **96234030711**
Option 2 ID : **96234030710**
Option 3 ID : **96234030712**
Option 4 ID : **96234030709**
Status : **Answered**
Chosen Option : **4**

EAD Educational Group

Q.43 The current drawn by a motor is determined by the stator impedance and _____applied across the terminals.

Ans
1. force
2. power
3. current
4. voltage ✔

Question ID : **9623407646**
Option 1 ID : **96234030584**
Option 2 ID : **96234030582**
Option 3 ID : **96234030581**
Option 4 ID : **96234030583**
Status : **Answered**
Chosen Option : **4**

Q.44 The flow rate of a single-phase pump can be changed by

Ans
1. Changing I/P voltage
2. Controlling the valve
3. Reducing the pipe size ✔
4. Changing I/P frequency

Question ID : **9623407671**
Option 1 ID : **96234030681**
Option 2 ID : **96234030683**
Option 3 ID : **96234030684**
Option 4 ID : **96234030682**
Status : **Answered**
Chosen Option : **1**

Q.45 In star delta motor, the starting current is:

Ans
1. ✔
Reduced approximately by 1/3 times as compared to the original
2.
Reduced approximately by 1/4 times as compared to the original
3.
Increased approximately by 1/3 times as compared to the original
4.
Increased approximately by ¼ times as compared to the original

Question ID : **9623407696**
Option 1 ID : **96234030781**
Option 2 ID : **96234030782**
Option 3 ID : **96234030783**
Option 4 ID : **96234030784**
Status : **Answered**
Chosen Option : **1**

Q.4

EAD Educational Group

6 Aquadag coating is most commonly used in CROs to:

Ans
1. absorb moisture
2. absorb the extra electrons emitted
3. absorb and emit rays
4. absorb rays emitted

Question ID : **9623407643**
Option 1 ID : **96234030570**
Option 2 ID : **96234030569**
Option 3 ID : **96234030572**
Option 4 ID : **96234030571**
Status : **Not Answered**
Chosen Option : **--**

Q.47 When an inductive load is connected, the power factor is:

Ans
1. Unity
2. Infinite
3. Lagging
4. Leading

Question ID : **9623407673**
Option 1 ID : **96234030691**
Option 2 ID : **96234030692**
Option 3 ID : **96234030690**
Option 4 ID : **96234030689**
Status : **Answered**
Chosen Option : **3**

Q.48 The eddy current loss occurs in which part of the DC machine?

Ans
1. Armature
2. Field
3. Commutator
4. Brushes

Question ID : **9623407681**
Option 1 ID : **96234030721**
Option 2 ID : **96234030723**
Option 3 ID : **96234030722**
Option 4 ID : **96234030724**
Status : **Answered**
Chosen Option : **1**

Q.49 1 HP is equivalent to how many watts?

Ans
1. 743
2. 746
3. 745

EAD Educational Group

✗ 4. 744

Question ID : **9623407675**
Option 1 ID : **96234030700**
Option 2 ID : **96234030697**
Option 3 ID : **96234030698**
Option 4 ID : **96234030699**
Status : **Answered**
Chosen Option : **2**

Q.50 Which among these is the heating element used in a steam iron?

Ans
✗ 1. Sealed tungsten tube
✓ 2. Mica press tungsten strip
✗ 3. Copper coil
✗ 4. Open tungsten coil

Question ID : **9623407669**
Option 1 ID : **96234030674**
Option 2 ID : **96234030675**
Option 3 ID : **96234030676**
Option 4 ID : **96234030673**
Status : **Answered**
Chosen Option : **2**

Q.51 Which of the below emits nearly monochromatic light?

Ans
✗ 1. Mercury vapor lamp
✗ 2. Bulb
✗ 3. Tubelight
✓ 4. Sodium vapor lamp

Question ID : **9623407685**
Option 1 ID : **96234030738**
Option 2 ID : **96234030740**
Option 3 ID : **96234030739**
Option 4 ID : **96234030737**
Status : **Answered**
Chosen Option : **4**

Q.52 The minimum insulation resistance value for a system running at a maximum voltage of 250 V is:

Ans
✗ 1. 1000 MΩ
✓ 2. 25 MΩ
✗ 3. 100 MΩ
✗ 4. 1000 GΩ

Question ID : **9623407666**
Option 1 ID : **96234030663**
Option 2 ID : **96234030661**
Option 3 ID : **96234030662**

EAD Educational Group

Option 4 ID : **96234030664**
Status : **Not Answered**
Chosen Option : **--**

Q.53 Identify the type of lug used for connecting aluminium cable to copper bus bar from the given options.

Ans
✗ 1. Insulated sleeve lug
✓ 2. Bi-metallic cable lug
✗ 3. Bi-metallic cable connector
✗ 4. Copper lug

Question ID : **9623407653**
Option 1 ID : **96234030612**
Option 2 ID : **96234030610**
Option 3 ID : **96234030611**
Option 4 ID : **96234030609**
Status : **Not Answered**
Chosen Option : **--**

Q.54 Which of the following is not a essential part of motor meter

Ans
✗ 1. Operating torque system
✗ 2. Revolution registering system
✓ 3. Inductive pickup
✗ 4. Braking system

Question ID : **9623407665**
Option 1 ID : **96234030659**
Option 2 ID : **96234030658**
Option 3 ID : **96234030660**
Option 4 ID : **96234030657**
Status : **Answered**
Chosen Option : **2**

Q.55 For household wiring and small units, the following should be used as a safety measure:

Ans
✓ 1. MCB
✗ 2. OCB
✗ 3. ACB
✗ 4. MCCB

Question ID : **9623407697**
Option 1 ID : **96234030785**
Option 2 ID : **96234030787**
Option 3 ID : **96234030786**
Option 4 ID : **96234030788**
Status : **Answered**
Chosen Option : **1**

Q.56 What is the insulation resistance test voltage required for an equipment running on maximum voltage of 600 V?

EAD Educational group

Ans
1. 300 V
2. 1000 V
3. 500 V
4. 100 V

Question ID : **9623407662**
Option 1 ID : **96234030647**
Option 2 ID : **96234030645**
Option 3 ID : **96234030646**
Option 4 ID : **96234030648**
Status : **Answered**
Chosen Option : **2**

Q.57 Ohm's law can be applied to

Ans
1. Resistor
2. Rectifier
3. Transformer
4. Zener Diode

Question ID : **9623407636**
Option 1 ID : **96234030542**
Option 2 ID : **96234030543**
Option 3 ID : **96234030544**
Option 4 ID : **96234030541**
Status : **Answered**
Chosen Option : **1**

Q.58 The temperature setting for a bi-metallic strip can be changed by:

Ans
1. Changing the current
2. Moving it close and away from a heating element
3. Changing I/P voltage
4. changing the frequency

Question ID : **9623407670**
Option 1 ID : **96234030680**
Option 2 ID : **96234030677**
Option 3 ID : **96234030678**
Option 4 ID : **96234030679**
Status : **Answered**
Chosen Option : **1**

Q.59 Alternators are usually rated in

Ans
1. Amperes
2. Volts/sec
3. watt
4. Kilovolt-amperes

EAD Educational Group

Question ID : **9623407634**
Option 1 ID : **96234030535**
Option 2 ID : **96234030533**
Option 3 ID : **96234030536**
Option 4 ID : **96234030534**
Status : **Answered**
Chosen Option : **4**

Q.60 To find real power, the apparent power has to be multiplied by:

Ans
✗ 1. Supply factor
✗ 2. Scaling factor
✗ 3. Resonance frequency
✓ 4. Power factor

Question ID : **9623407677**
Option 1 ID : **96234030706**
Option 2 ID : **96234030707**
Option 3 ID : **96234030705**
Option 4 ID : **96234030708**
Status : **Answered**
Chosen Option : **4**

Q.61 For a system with 230 VAC, 5 A current and lag of 30°, what's the reactive power?

Ans
✗ 1. 275 VAR
✗ 2. 675 VAR
✗ 3. 175 VAR
✓ 4. 575 VAR

Question ID : **9623407691**
Option 1 ID : **96234030762**
Option 2 ID : **96234030763**
Option 3 ID : **96234030761**
Option 4 ID : **96234030764**
Status : **Answered**
Chosen Option : **4**

Q.62 What is the relation between line voltage and phase voltage in a delta connection?

Ans
✗ 1. Line voltage = $\sqrt{2}$ phase voltage
✗ 2. Line voltage = $\sqrt{3}$ phase voltage
✓ 3. Line voltage = phase voltage
✗ 4. Line voltage = ½ phase voltage

Question ID : **9623407700**
Option 1 ID : **96234030799**
Option 2 ID : **96234030798**
Option 3 ID : **96234030797**
Option 4 ID : **96234030800**
Status : **Answered**

EAD Educational Group

Chosen Option : **2**

Q.63 What is the allowable frequency variation as per IE rule of safety?

Ans
✗ 1. 10%
✓ 2. 3%
✗ 3. 5%
✗ 4. 8%

Question ID : **9623407664**
Option 1 ID : **96234030656**
Option 2 ID : **96234030653**
Option 3 ID : **96234030654**
Option 4 ID : **96234030655**
Status : **Answered**
Chosen Option : **3**

Q.64 Majority charge carriers in n-type semiconductors are:

Ans
✓ 1. electrons
✗ 2. holes
✗ 3. neutrons
✗ 4. protons

Question ID : **9623407652**
Option 1 ID : **96234030606**
Option 2 ID : **96234030605**
Option 3 ID : **96234030607**
Option 4 ID : **96234030608**
Status : **Answered**
Chosen Option : **1**

Q.65 For a given output and speed, a universal motor as compared to 220 V, 50 Hz supply will require:

Ans
✓ 1. Low voltage at low frequency
✗ 2. Low voltage at high frequency
✗ 3. High voltage at low frequency
✗ 4. High voltage at high frequency

Question ID : **9623407659**
Option 1 ID : **96234030634**
Option 2 ID : **96234030635**
Option 3 ID : **96234030633**
Option 4 ID : **96234030636**
Status : **Not Answered**
Chosen Option : **--**

Q.66 KVAR meters are used to measure the_____ component of KVA in a three-phase circuit.

Ans
✗ 1. Faraday
✗ 2. Lorentz

EAD Educational Group

✗ 3. Biot-Savart's

✓ 4. Wattless

Question ID : **9623407676**
Option 1 ID : **96234030701**
Option 2 ID : **96234030702**
Option 3 ID : **96234030704**
Option 4 ID : **96234030703**
Status : **Answered**
Chosen Option : **4**

Q.67 Which transformer (from the below) is used in a servo stabilizer?

Ans

✗ 1. Step-up transformer

✗ 2. Step-down transformer

✗ 3. Multi-tap transformer

✓ 4. Auto transformer

Question ID : **9623407627**
Option 1 ID : **96234030508**
Option 2 ID : **96234030506**
Option 3 ID : **96234030507**
Option 4 ID : **96234030505**
Status : **Answered**
Chosen Option : **4**

Q.68 A voltmeter provides the path for:

Ans

✓ 1. Minimum current

✗ 2. Minimum voltage

✗ 3. Maximum voltage

✗ 4. Maximum current

Question ID : **9623407629**
Option 1 ID : **96234030514**
Option 2 ID : **96234030516**
Option 3 ID : **96234030515**
Option 4 ID : **96234030513**
Status : **Answered**
Chosen Option : **1**

Q.69 Which tool is used for finishing a circular hole?

Ans

✗ 1. Chisel

✓ 2. Half round file

✗ 3. Drill

✗ 4. Flat file

Question ID : **9623407655**
Option 1 ID : **96234030618**
Option 2 ID : **96234030619**

EAD Educational Group

Option 3 ID : **96234030617**
Option 4 ID : **96234030620**
Status : **Answered**
Chosen Option : **2**

Q.70 The starting torque of an induction motor is _____ when rotor resistance equals rotor reactance.

Ans
1. Minimum ✗
2. Constant ✗
3. Maximum ✓
4. Zero ✗

Question ID : **9623407683**
Option 1 ID : **96234030732**
Option 2 ID : **96234030731**
Option 3 ID : **96234030729**
Option 4 ID : **96234030730**
Status : **Answered**
Chosen Option : **3**

Q.71 Soldering iron bit is made up of:

Ans
1. Tin ✗
2. Steel ✗
3. Brass ✗
4. Copper ✓

Question ID : **9623407638**
Option 1 ID : **96234030551**
Option 2 ID : **96234030552**
Option 3 ID : **96234030549**
Option 4 ID : **96234030550**
Status : **Answered**
Chosen Option : **1**

Q.72 What is the use of extended cable of an end pole?

Ans
1. Excess wire tie-up ✗
2. Preventing the pole from bending ✓
3. Earthing line ✗
4. Voltage testing ✗

Question ID : **9623407637**
Option 1 ID : **96234030548**
Option 2 ID : **96234030547**
Option 3 ID : **96234030546**
Option 4 ID : **96234030545**
Status : **Not Answered**
Chosen Option : **--**

Q.73 The function of a trigger level knob on a CRO is:

EAD Educational Group

Ans
1. To change the sweep speeds of time base
2. To change the length of time base
3. To control the intensity of the trace
4.
To change the level of input signal required to get stable display on scope of the selected channel

Question ID : **9623407657**
Option 1 ID : **96234030625**
Option 2 ID : **96234030628**
Option 3 ID : **96234030627**
Option 4 ID : **96234030626**
Status : **Answered**
Chosen Option : **4**

Q.74 The principle of solar power is based on:

Ans
1. Hydroelectric effect
2. Thermoelectric effect
3. Photovoltaic effect
4. Fission

Question ID : **9623407682**
Option 1 ID : **96234030728**
Option 2 ID : **96234030727**
Option 3 ID : **96234030725**
Option 4 ID : **96234030726**
Status : **Answered**
Chosen Option : **3**

Q.75 Which lamp has the best Colour Rendering Index (CRI)?

Ans
1. High pressure sodium vapour lamp
2. Incandescent lamp
3. LED lamp
4. Fluorescent lamp

Question ID : **9623407694**
Option 1 ID : **96234030776**
Option 2 ID : **96234030775**
Option 3 ID : **96234030773**
Option 4 ID : **96234030774**
Status : **Answered**
Chosen Option : **3**

EAD Educational Group